地図記号テスト -2

つぎの地図記号が何をあらわしているか、（　　）の中に書きなさい。

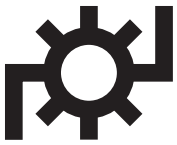 ( )	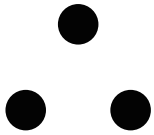 ( )	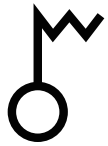 ( )	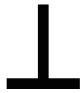 ( )
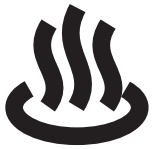 ( )	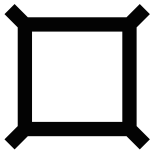 ( )	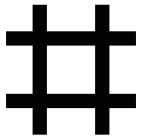 ( )	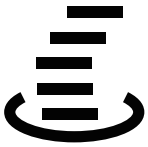 ( )
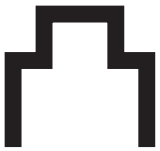 ( )	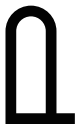 ( )	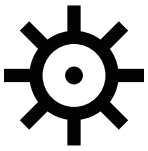 ( )	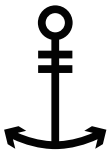 ( )
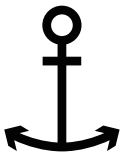 ( )	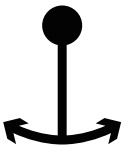 ( )	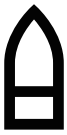 ( )	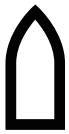 ( )
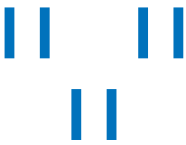 ( )	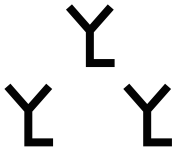 ( )	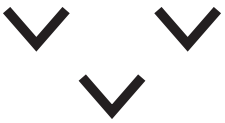 ( )	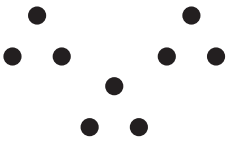 ( )
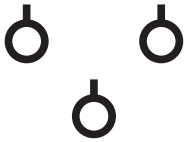 ( )	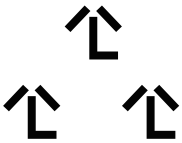 ( )	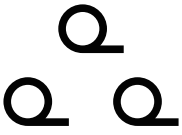 ( )	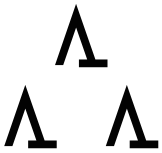 ( )
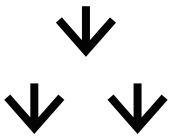 ( )	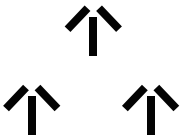 ( )	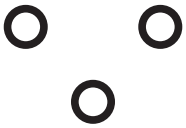 ( )	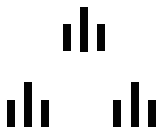 ( )

ちびむすドリル　この学習プリントは、ちびむすドリル 検索 で無料ダウンロードできます。