11 たしざん

がつ	なまえ
にち	

おうちのかたへ
「ふえるといくつになるか」という，たし算を“式”で表す練習です。絵と同じ数がきちんと書けているか，注意して見てあげましょう。

たしざんを　しましょう。

□と　□に　すうじを　かきましょう。

はじめの　かず

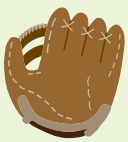

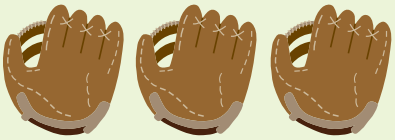

ふえると

しき　□　たす ＋　□　は ＝　□

はじめの　かず

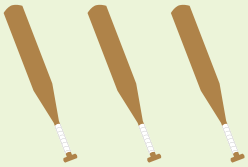

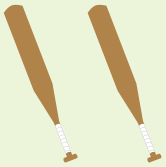

ふえると

しき　□　たす ＋　□　は ＝　□

新興出版社啓林館 & ちびむすドリル スペシャルコラボ企画
幼児向けドリル おうちレッスン
小学校入学前に必要な資質・能力が身につく構成！
少しだけ「できる子」になるための要素をプラス！
おうちレッスン or 教科書ぴったりテスト 検索
おうちレッスン 公式サイトは こちら
家庭学習の定番！ 通信教育より断然安い！ 教科書ぴったりテスト 公式サイトはこちら