10までの　かずの　ひきざん

こたえが　おなじに　なる　みぎと　ひだりの　ひきざんを　せんで　むすびましょう。

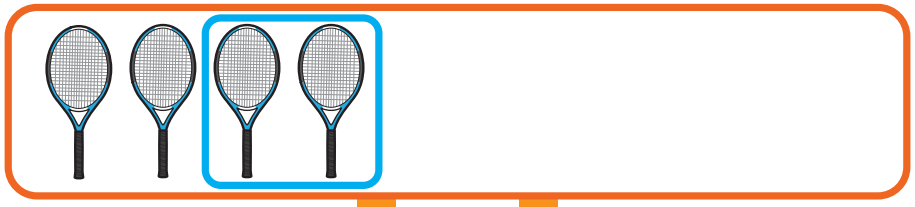

4 − 2 = 2

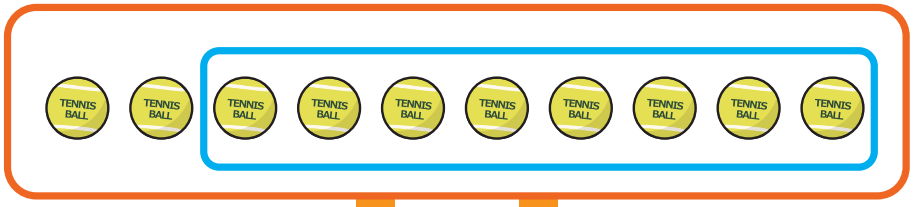

10 − 8 = 2

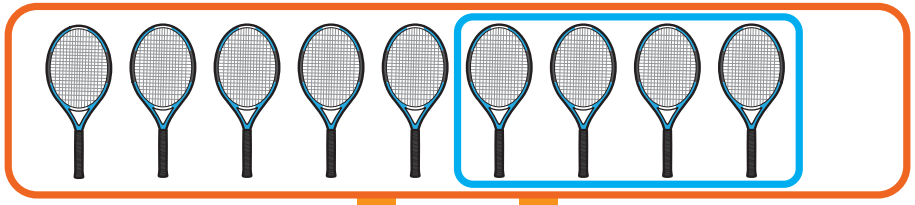

9 − 4 = 5

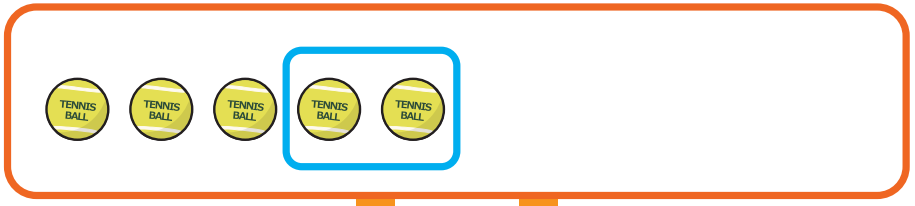

5 − 2 = 3

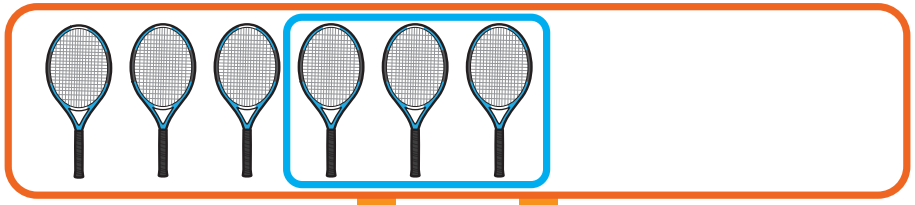

6 − 3 = 3

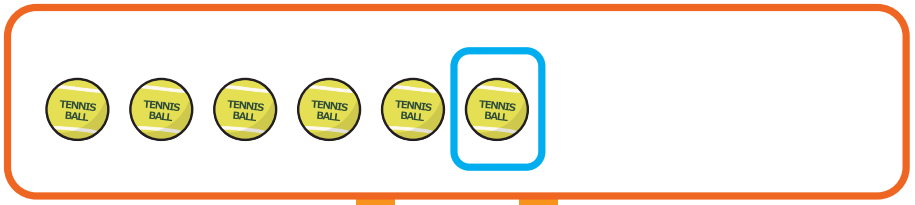

6 − 1 = 5

このプリントはウェブサイトで無料ダウンロードできます。　(c) 幼児の学習素材館　http://happylilac.net/kisetsu-sozai.html