10までの かずの ひきざん

がつ	にち	なまえ

ひきざんを　しましょう。

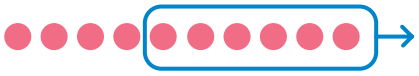

10 − 6 ＝ □

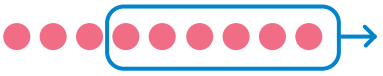

9 − 6 ＝ □

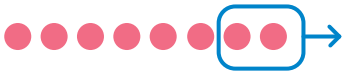

8 − 2 ＝ □

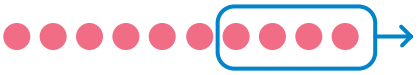

10 − 4 ＝ □

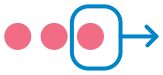

3 − 1 ＝ □

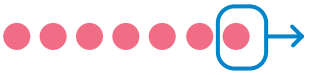

7 − 1 ＝ □

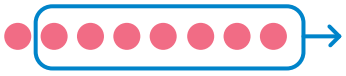

8 − 7 ＝ □

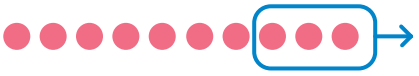

10 − 3 ＝ □

このプリントはウェブサイトで無料ダウンロードできます。　(c) 幼児の学習素材館　http://happylilac.net/kisetsu-sozai.html