いくつと いくつ

がつ	にち	なまえ

10は いくつと いくつでしょう。

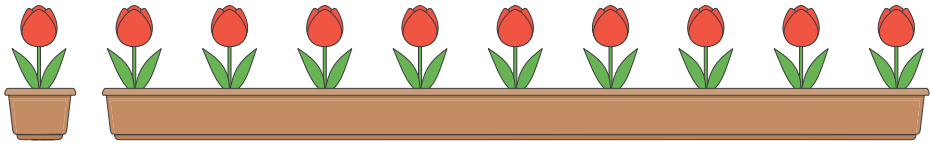

1 と 9

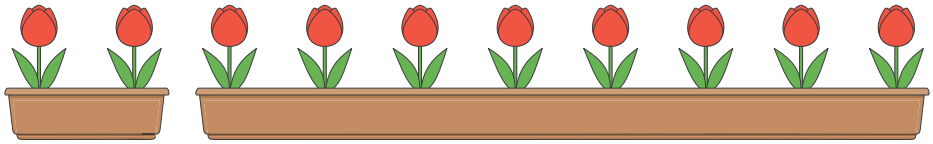

2 と 8

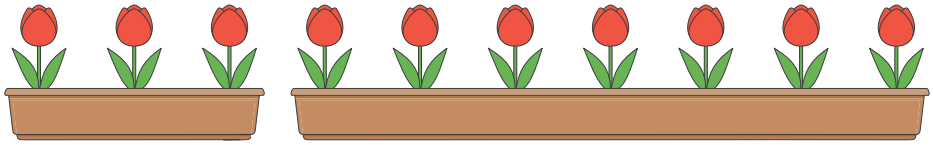

3 と 7

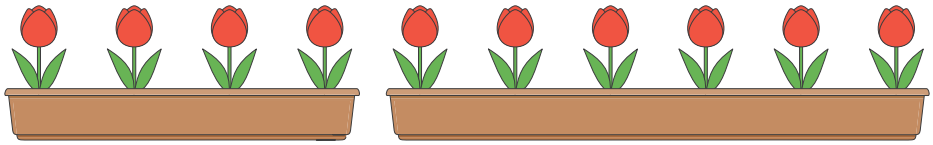

4 と 6

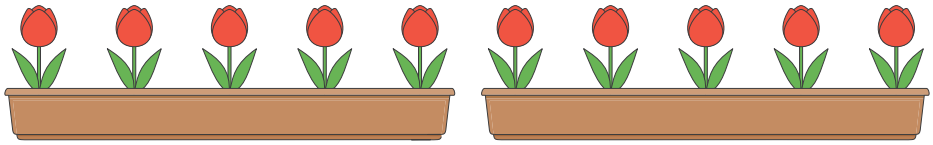

5 と 5

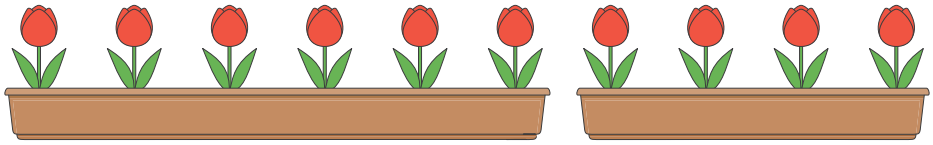

6 と 4

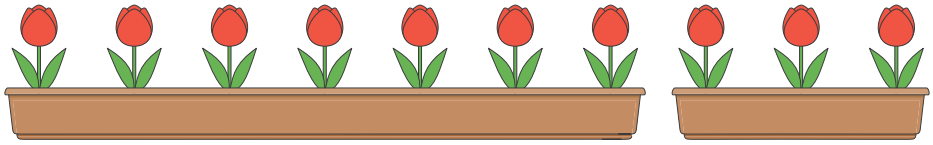

7 と 3

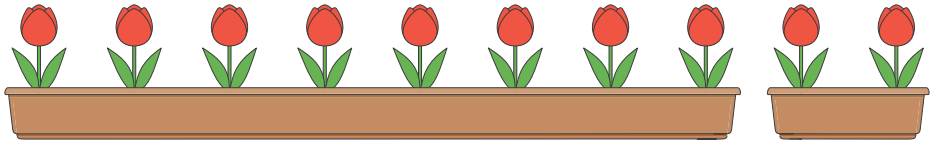

8 と 2

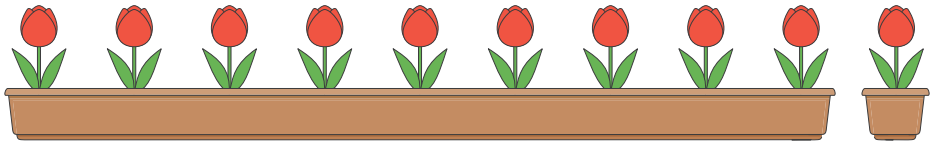

9 と 1

このプリントはウェブサイトで無料ダウンロードできます。 (c) 幼児の学習素材館 http://happylilac.net/kisetsu-sozai.html