三角定規の角度・三角形のかき方（1）

名前

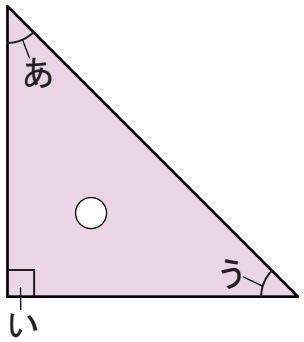

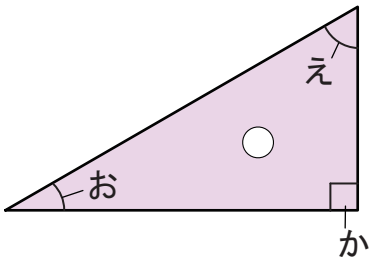

☆　三角定規の角度は、それぞれ何度でしょう。

答え　あ＿＿＿＿　い＿＿＿＿　う＿＿＿＿　え＿＿＿＿　お＿＿＿＿　か＿＿＿＿

☆　つぎのような三角形をかきましょう。

（1）

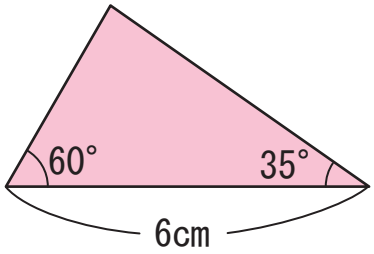

（2）

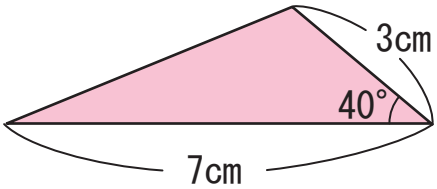

（3）

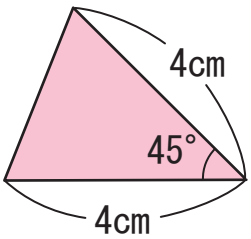

このプリントはウェブサイトで無料ダウンロードできます。(C) 小学生の学習教材【ちびむすドリル】 http://happylilac.net/syogaku.html

三角定規の角度・三角形のかき方（2）

名前

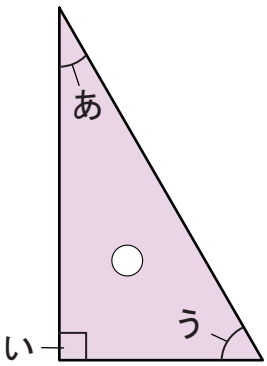

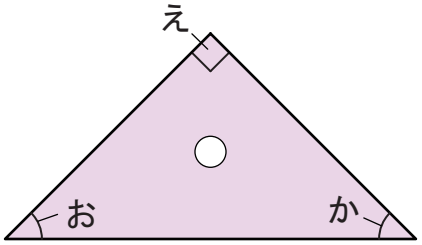

☆　三角定規の角度は、それぞれ何度でしょう。

答え　あ＿＿＿＿　い＿＿＿＿　う＿＿＿＿　え＿＿＿＿　お＿＿＿＿　か＿＿＿＿

☆　つぎのような三角形をかきましょう。

（1）

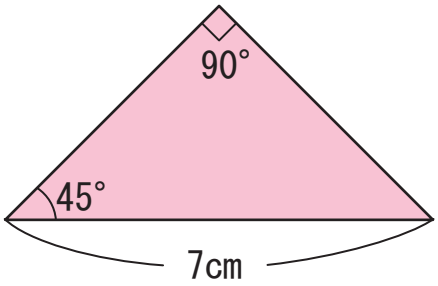

（2）

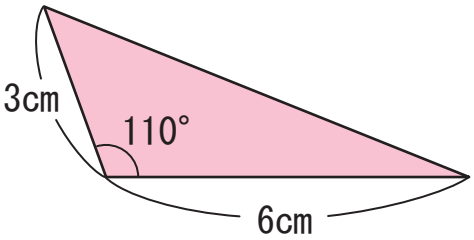

（3）

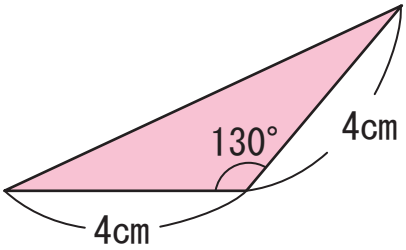

このプリントはウェブサイトで無料ダウンロードできます。(C) 小学生の学習教材【ちびむすドリル】 http://happylilac.net/syogaku.html

三角定規の角度・三角形のかき方（3）

名前

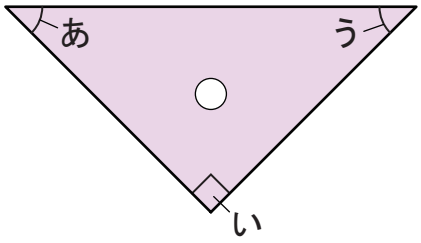

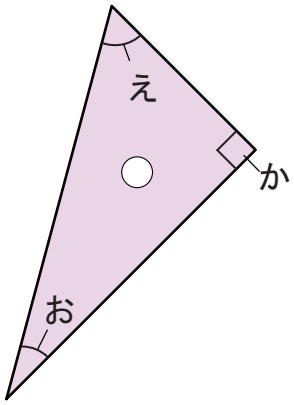

☆　三角定規の角度は、それぞれ何度でしょう。

答え　あ＿＿＿＿　い＿＿＿＿　う＿＿＿＿　え＿＿＿＿　お＿＿＿＿　か＿＿＿＿

☆　つぎのような三角形をかきましょう。

（1）

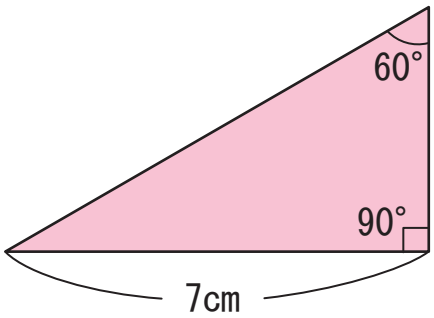

（2）

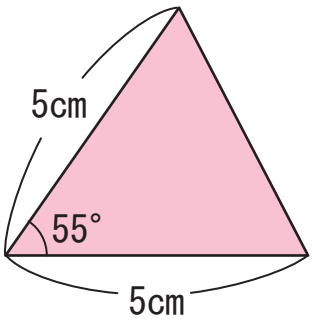

（3）

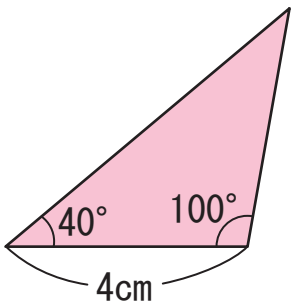

このプリントはウェブサイトで無料ダウンロードできます。(C) 小学生の学習教材【ちびむすドリル】 http://happylilac.net/syogaku.html

三角定規の角度・三角形のかき方（4）

名前

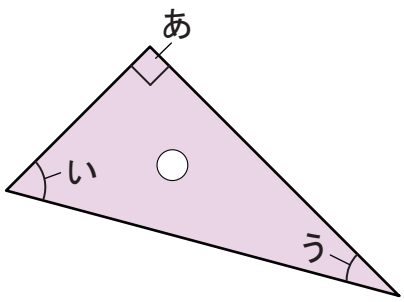

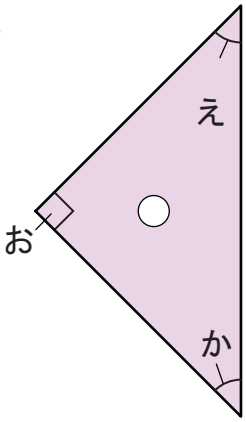

☆　三角定規の角度は、それぞれ何度でしょう。

答え　あ＿＿＿＿　い＿＿＿＿　う＿＿＿＿　え＿＿＿＿　お＿＿＿＿　か＿＿＿＿

☆　つぎのような三角形をかきましょう。

（1）

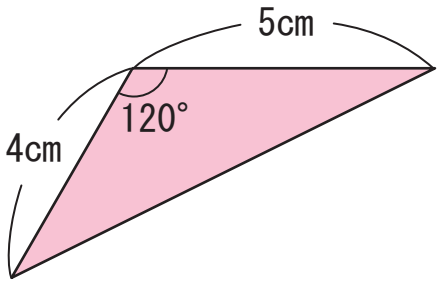

（2）

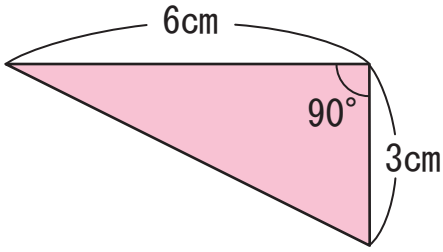

（3）

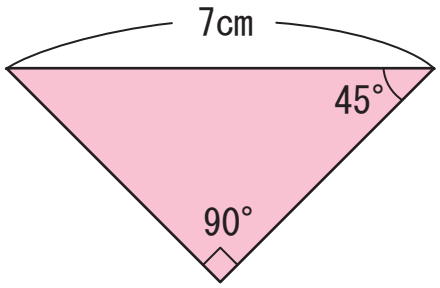

このプリントはウェブサイトで無料ダウンロードできます。(C) 小学生の学習教材【ちびむすドリル】 http://happylilac.net/syogaku.html

三角定規の角度・三角形のかき方（5）

名前

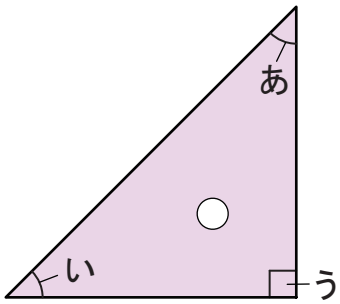

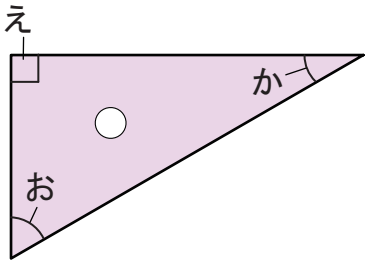

☆　三角定規の角度は、それぞれ何度でしょう。

答え　あ＿＿＿＿　い＿＿＿＿　う＿＿＿＿　え＿＿＿＿　お＿＿＿＿　か＿＿＿＿

☆　つぎのような三角形をかきましょう。

（1）

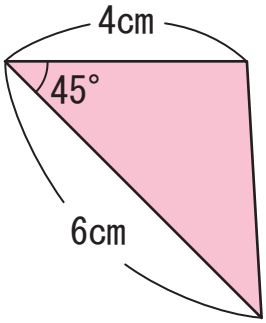

（2）

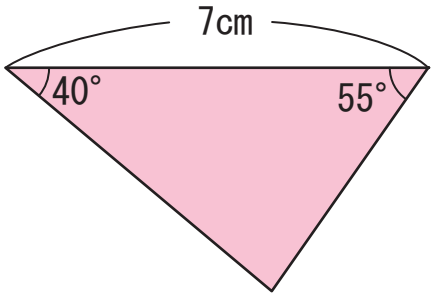

（3）

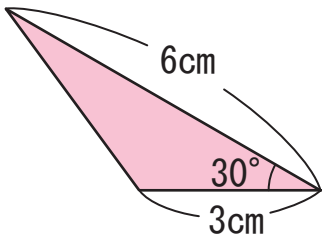

このプリントはウェブサイトで無料ダウンロードできます。(C) 小学生の学習教材【ちびむすドリル】 http://happylilac.net/syogaku.html