たしざん -1

がつ	にち	なまえ

たしざんを　しましょう。

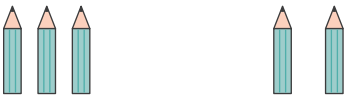

3 ＋ 2 ＝ □

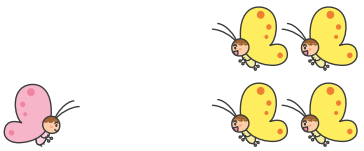

1 ＋ 4 ＝ □

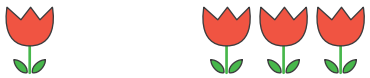

1 ＋ 3 ＝ □

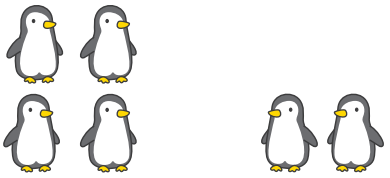

4 ＋ 2 ＝ □

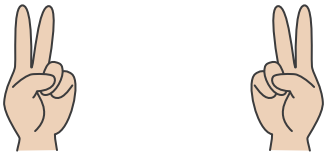

2 ＋ 2 ＝ □

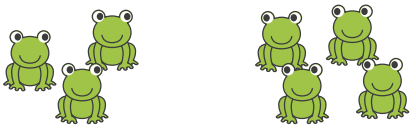

3 ＋ 4 ＝ □

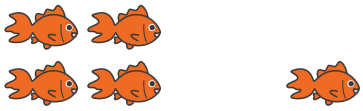

4 ＋ 1 ＝ □

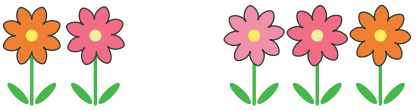

2 ＋ 3 ＝ □

このプリントはウェブサイトで無料ダウンロードできます。　(c) 幼児の学習素材館　http://happylilac.net/kisetsu-sozai.html